**Lista de exercícios de fixação sobre Aldeídos e Cetonas – nº 1**
**1012020 - Química Orgânica II (2023) – Farmácia Noturno**

**1.** Escreva o mecanismo das transformações abaixo:

a)

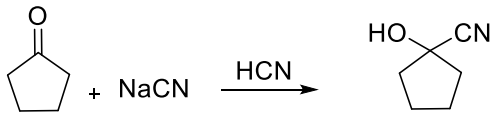


b)

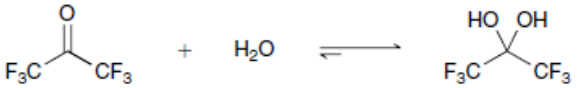


c)

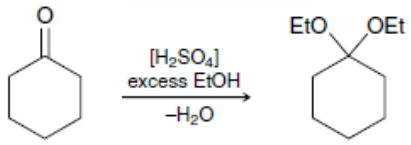


d)

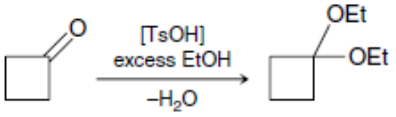


e)

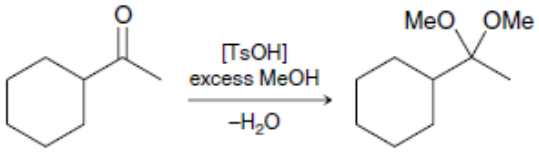


f)

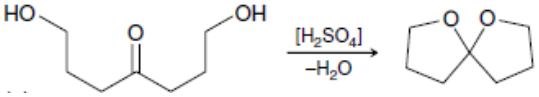


g)

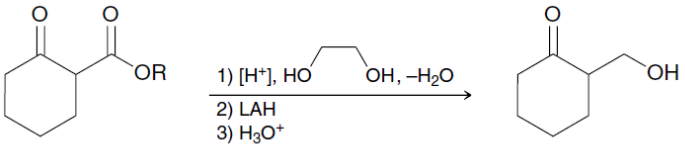


h)

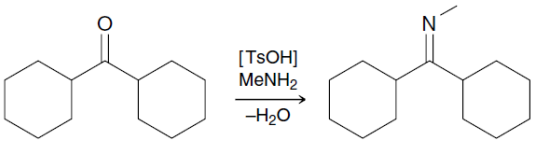


i)

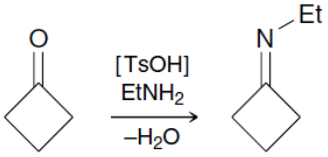

j)

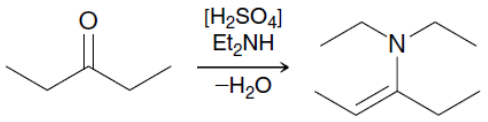
O
[H2SO4]
Et2NH
–H2O
N

l)

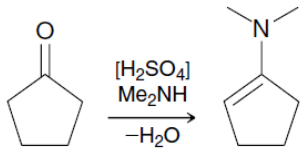
O
[H2SO4]
Me2NH
–H2O
N

m)

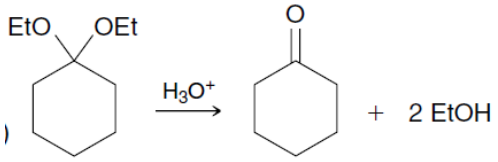
EtO
OEt
H3O+
O
+ 2 EtOH

n)

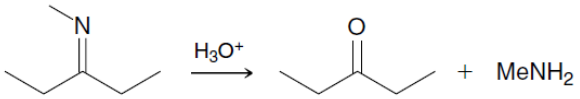
N
H3O+
O
+ MeNH2

o)

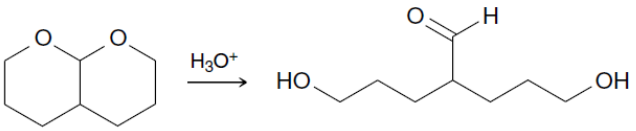
O
O
H3O+
O
H
HO
OH

p)

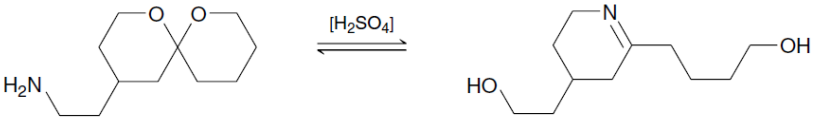
O
O
H2N
[H2SO4]
N
OH
HO

q)

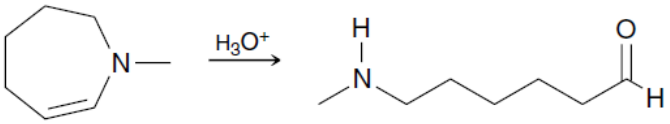
N
H3O+
H
N
O
H

r)

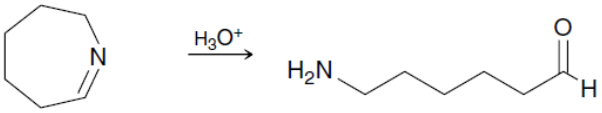
N
H3O+
O
H2N
H

s)

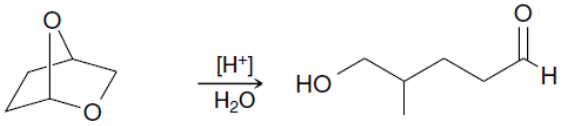
O
O
[H+]
H2O
HO
O
H

t)

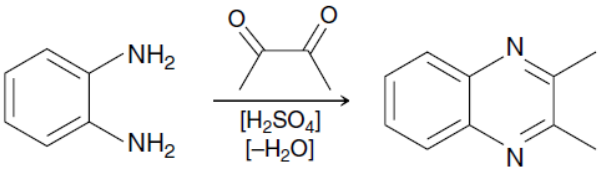
NH2
NH2
O
O
[H2SO4]
[–H2O]
N
N

u)

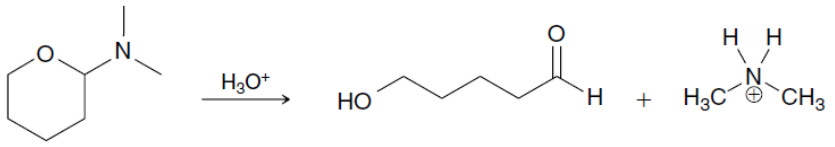
O
N
H3O+
HO
O
H
+
H H
N
H3C
CH3

v)

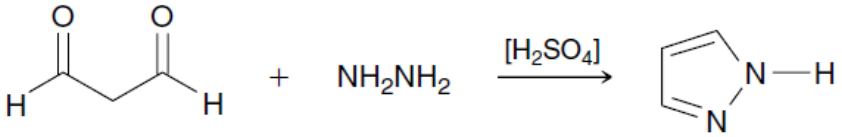
O
O
H
H
+
NH2NH2
[H2SO4]
N
H
N

x)

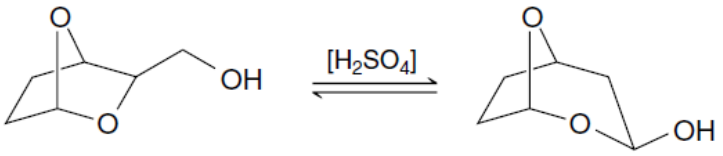
O
OH
O
[H2SO4]
O
O
OH

z)

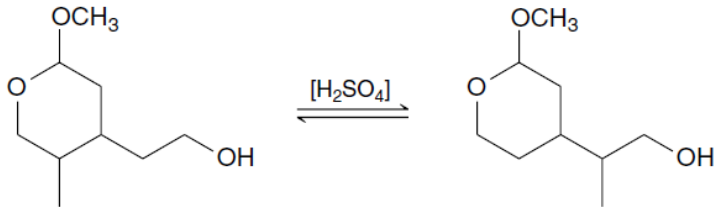
OCH3
O
OH
[H2SO4]
OCH3
O
OH

w)

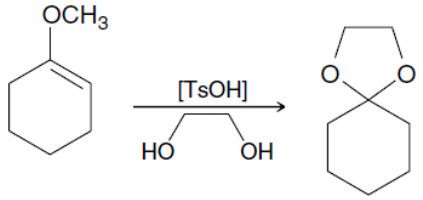
OCH3
[TsOH]
HO
OH
O
O

y)

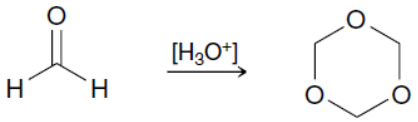
O
H
H
[H3O+]
O
O
O

k)

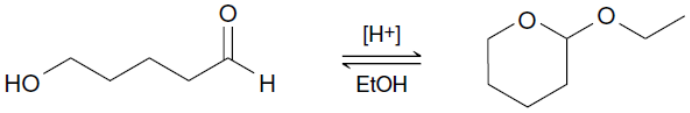
O
HO
H
[H+]
EtOH
O
O