PEF-3208 Fundamentos de Mecânica das Estruturas

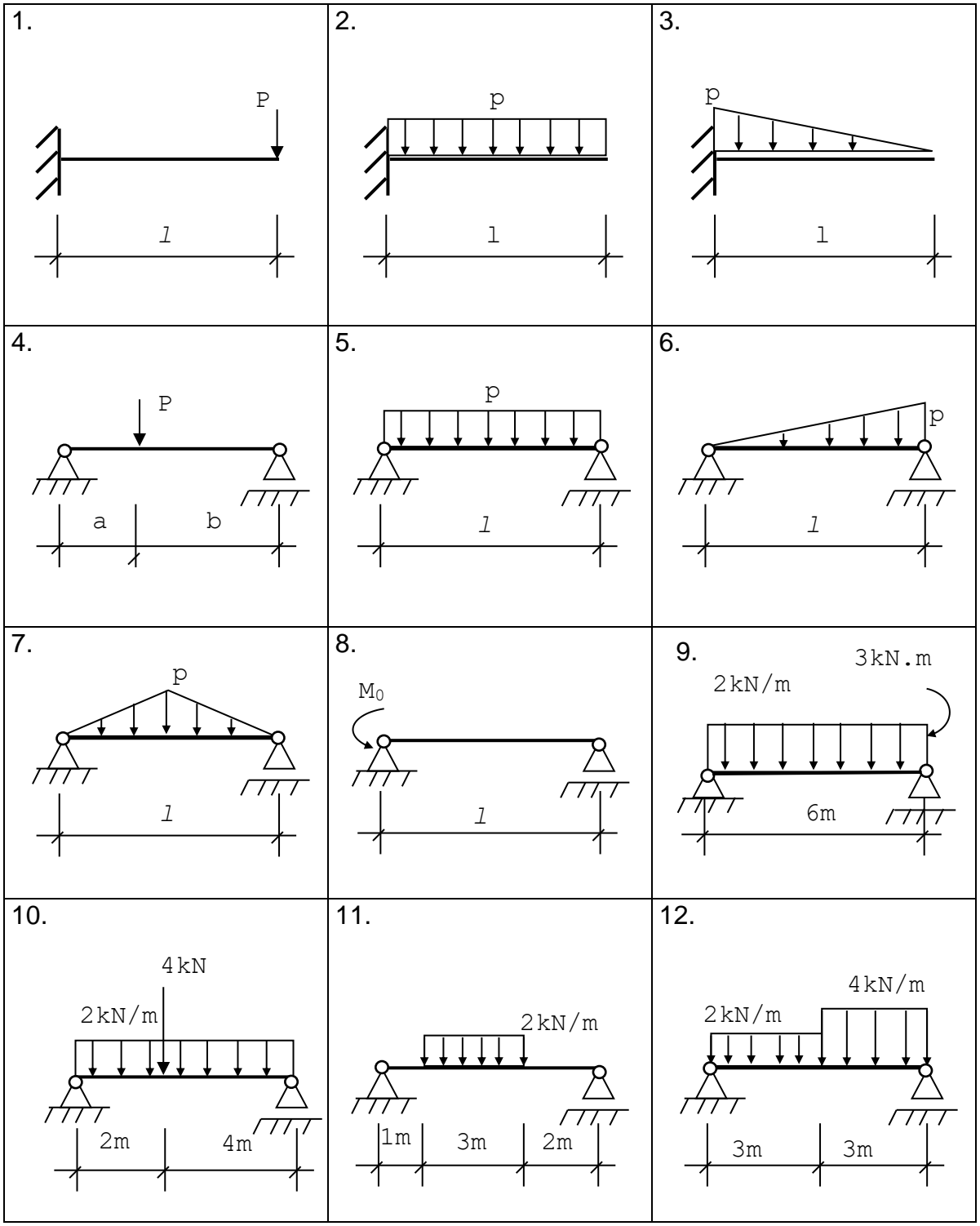

Determine as reações de apoio e trace os diagramas de N, V e M