Q3) STFT – Short-Time Fourier Transform

1 – Draw (sketch) the corresponding waveforms of the following spectrograms.

a)

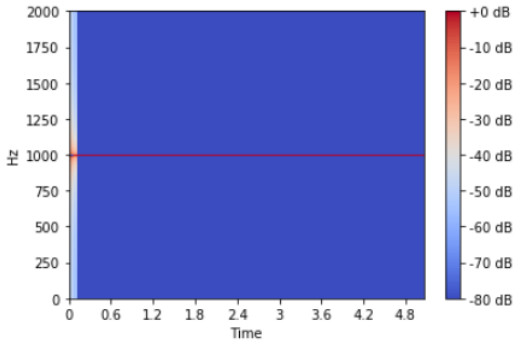

b)

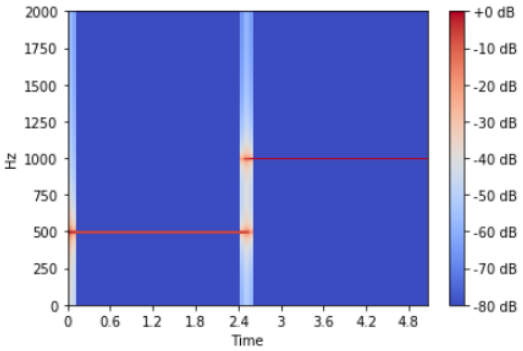

c)

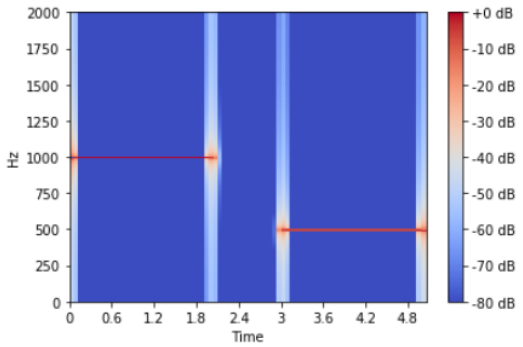

d)

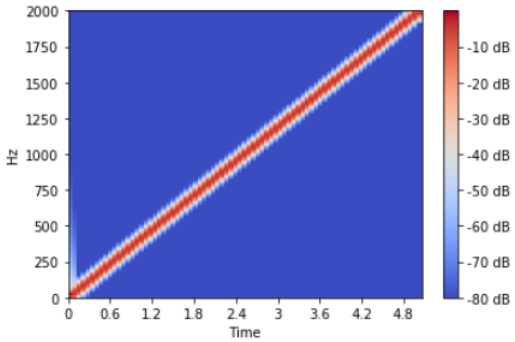

e)

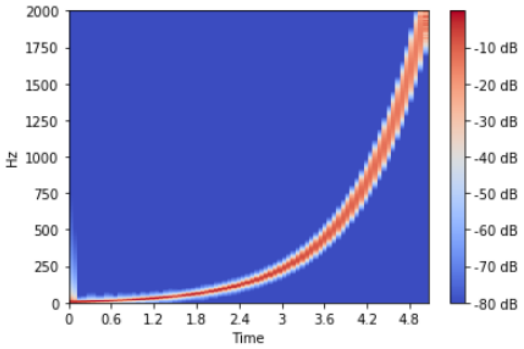

f)

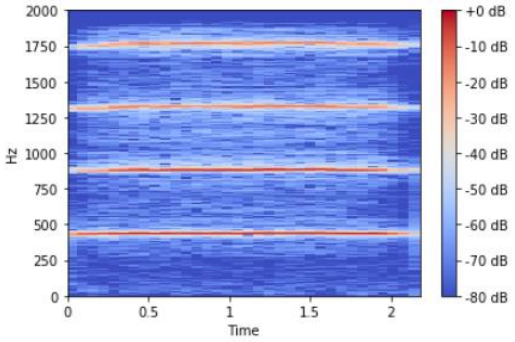

2 -

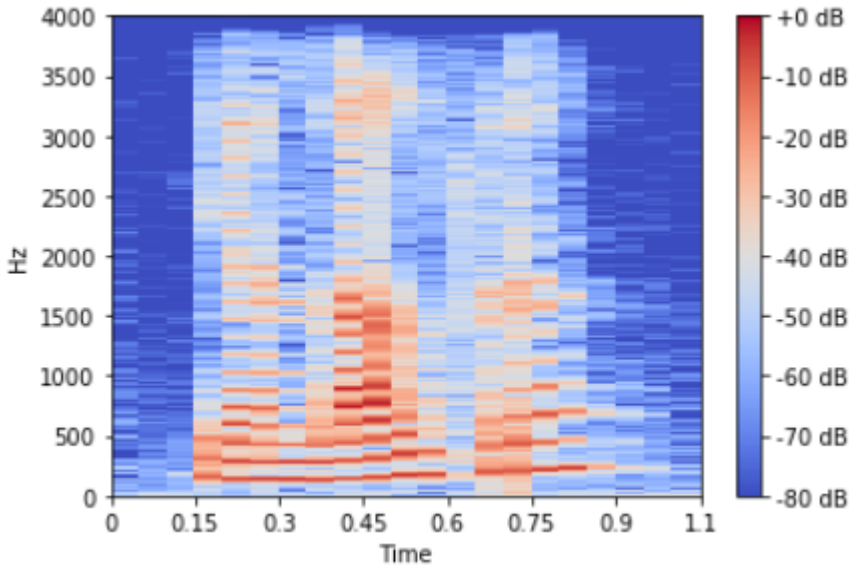

The following figure is the spectrogram of a speech signal. What is the sampling rate of this signal?

3 –

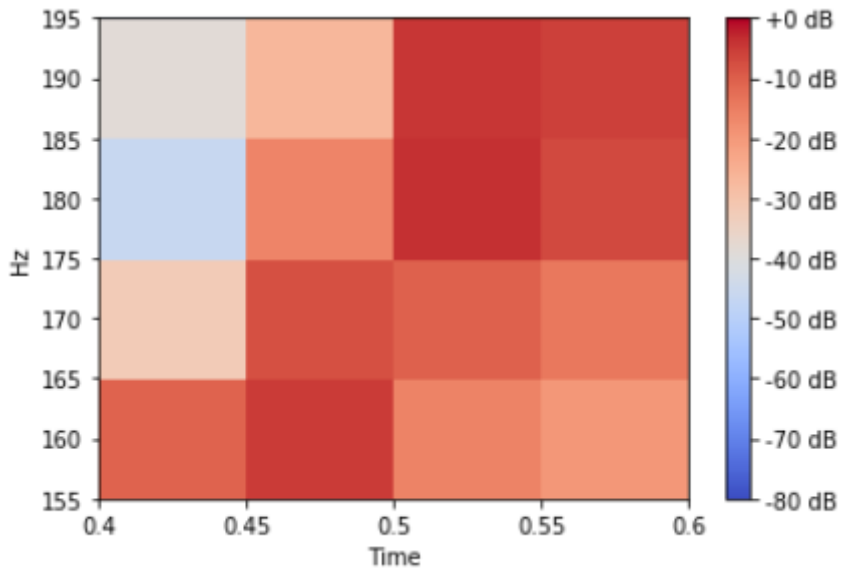

The following figure is a zoom-in of the above spectrogram. Calculate the frequency resolution and the window size (in samples)?

4 – Estimate the temporal resolution and calculate the hop size (in samples).